6

DepED
DEPARTMENT OF EDUCATION

Science

Quarter 1 – Module 1

Lesson 2: Differentiating a Solute from a Solvent

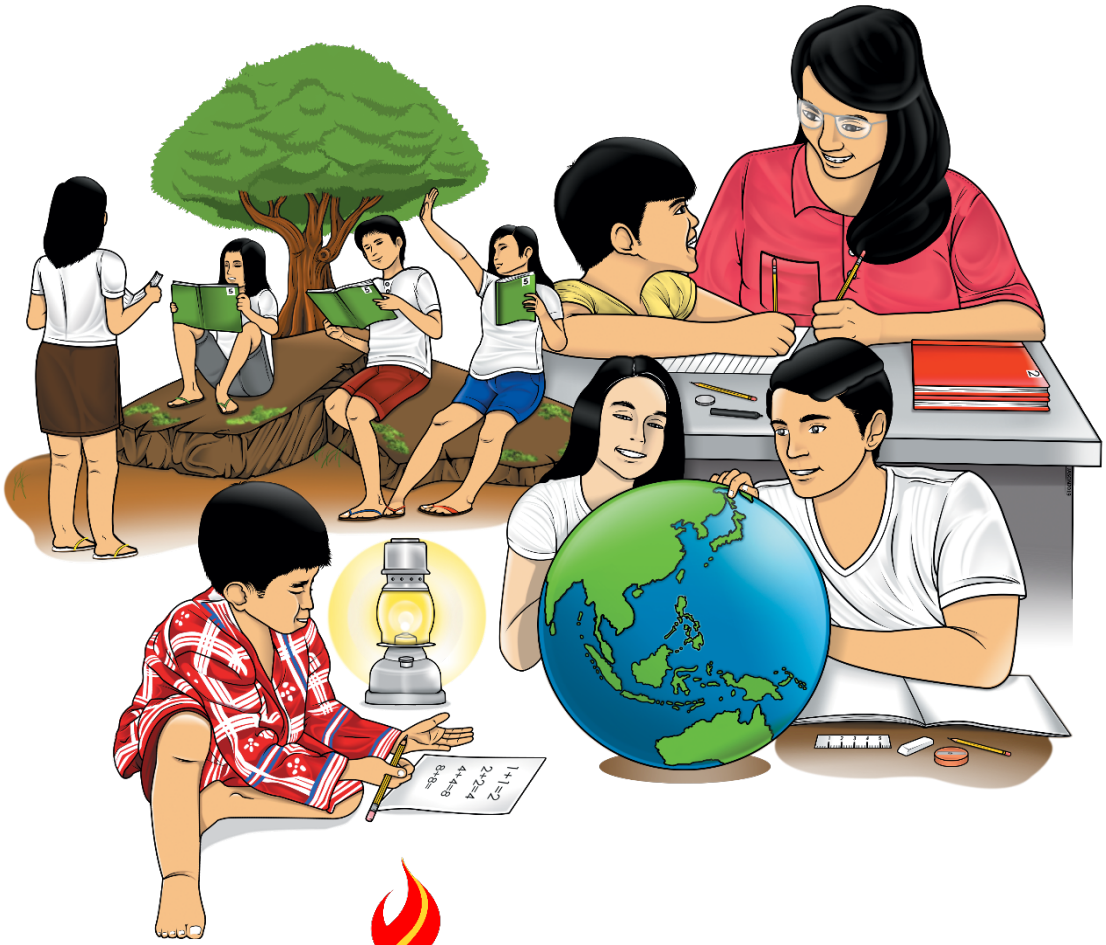

ALTERNATIVE DELIVERY MODE
ADM

GOVERNMENT PROPERTY
NOT FOR SALE

Science – Grade 6
Alternative Delivery Mode
Quarter 1 – Module 1 Lesson 2: Differentiating a Solute form a Solvent
First Edition, 2020

Republic Act 8293, section 176 states that: No copyright shall subsist in any work of the Government of the Philippines. However, prior approval of the government agency or office wherein the work is created shall be necessary for exploitation of such work for profit. Such agency or office may, among other things, impose as a condition the payment of royalties.

Borrowed materials (i.e., songs, stories, poems, pictures, photos, brand names, trademarks, etc.) included in this module are owned by their respective copyright holders. Every effort has been exerted to locate and seek permission to use these materials from their respective copyright owners. The publisher and authors do not represent nor claim ownership over them.

Published by the Department of Education
Secretary: Leonor Magtolis Briones
Undersecretary: Diosdado M. San Antonio

Development Team of the Module

Authors: Nancy N. Torres, Judy C. Villanueva, Jamicah B. Barcenal, Juliemar D. Lestimoso

Editor: Ma. Ana C. Ebon

Reviewers: Marilou D. Aribas, Ana Maria M. Espende, Eleah Joy T. Poneles

Illustrators: Ronald R. Castillo, Kharlo L. Gambale

Layout Artist: Roxan E. Del Castillo,Lance Robert V. Legario

Graphic Artist: Gilbert Paulo C. Pagapang

Management Team: Ramir B. Uytico, Pedro T.Escobarte
Allan B. Yap,Ermi V. Miranda
Elena P. Gonzaga, Donald T. Genine
Rovel R. Salcedo, Ma. Lourdes V.Teodoro
Ma. Ana C. Ebon, Raymund L. Santiago

Printed in the Philippines by _____

Department of Education – Region VI-Western Visayas
Office Address: Duran Street, Iloilo City, Philippines, 5000
Telefax: (033) 336-2816, (033) 509-7653
E-mail Address: deped6@deped.gov.ph

6

Science

Quarter 1 – Module 1
Lesson 2: Differentiating a Solute from a Solvent

DepED
DEPARTMENT OF EDUCATION

Introductory Message

The Self-Learning Module (SLM) is prepared so that you, our dear learners, can continue your studies and learn while at home. Activities, questions, directions, exercises, and discussions are carefully stated for you to understand each lesson.

Each SLM is composed of different parts. Each part shall guide you step-by-step as you discover and understand the lesson prepared for you.

Pre-tests are provided to measure your prior knowledge on lessons in each SLM. This will tell you if you need to proceed on completing this module or if you need to ask your facilitator or your teacher's assistance for better understanding of the lesson. At the end of each module, you need to answer the post-test to self-check your learning. Answer keys are provided for each activity and test. We trust that you will be honest in using these.

In addition to the material in the main text. Notes to the Teacher are also provided to our facilitators and parents for strategies and reminders on how they can best help you on your home-based learning.

Please use this module with care. Do not put unnecessary marks on any part of this SLM. Use a separate sheet of paper in answering the exercises and tests. And read the instructions carefully before performing each task.

If you have any questions in using this SLM or any difficulty in answering the tasks in this module, do not hesitate to consult your teacher or facilitator.

Thank you.

For the learner:

Welcome to the **Science 6** Alternative Delivery Mode (ADM) Module on **Differentiating a Solute from a Solvent!**

This module was designed to provide you with fun and meaningful opportunities for guided and independent learning at your own pace and time. You will be enabled to process the contents of the learning resource while being an active learner.

This module has the following parts and corresponding icons:

What I Need to Know	This will give you an idea of the skills or competencies you are expected to learn in the module.
What I Know	This part includes an activity that aims to check what you already know about the lesson to take. If you get all the answers correct (100%), you may decide to skip this module.
What's In	This is a brief drill or review to help you link the current lesson with the previous one.
What's New	In this portion, the new lesson will be introduced to you in various ways; a story, a song, a poem, a problem opener, an activity or a situation.
What is It	This section provides a brief discussion of the lesson. This aims to help you discover and understand new concepts and skills.
What's More	This comprises activities for independent practice to solidify your understanding and skills of the topic. You may check the answers to the exercises using the Answer Key at the end of the module.
What I Have Learned	This includes questions or blank sentence/paragraph to be filled in to process what you learned from the lesson.

DepED
DEPARTMENT OF EDUCATION

What I Can Do	This section provides an activity which will help you transfer your new knowledge or skill into real life situations or concerns.
Assessment	This is a task which aims to evaluate your level of mastery in achieving the learning competency.
Additional Activities	In this portion, another activity will be given to you to enrich your knowledge or skill of the lesson learned.
Answer Key	This contains answers to all activities in the module.

At the end of this module you will also find:

References	This is a list of all sources used in developing this module.

The following are some reminders in using this module:

1. Use the module with care. Do not put unnecessary mark/s on any part of the module. Use a separate sheet of paper in answering the exercises.
2. Don't forget to answer *What I Know* before moving on to the other activities included in the module.
3. Read the instruction carefully before doing each task.
4. Observe honesty and integrity in doing the tasks and checking your answers.
5. Finish the task at hand before proceeding to the next.
6. Return this module to your teacher/facilitator once you are through with it.

If you encounter any difficulty in answering the tasks in this module, do not hesitate to consult your teacher or facilitator. Always bear in mind that you are not alone.

We hope that through this material, you will experience meaningful learning and gain deep understanding of the relevant competencies. You can do it

What I Need to Know

This module was designed and written with you in mind. It is here to help you master the matter. The scope of this module permits it to be used in many different learning situations. The language used recognizes the diverse vocabulary level of students. The lessons are arranged to follow the standard sequence of the course. But the order in which you read them can be changed to correspond with the textbook you are now using.

After going through this module, you are expected to be able to:

- Differentiate a solute from solvent

What I Know

Directions: Choose the letter of the correct answer. Use a separate sheet for your answer.

1. Which of the following materials can be dissolved?
   a. Stone c. salt
   b. leaf d. cloth

2. If you are going to mix hot water and coffee powder what will happen?
   a. The coffee powder will not dissolve in water.
   b. The coffee powder will dissolve in water thoroughly.
   c. The coffee powder will dissolve in water partially.
   d. None of the above

3. This is formed when one substance is dissolved in another substance.
   a. solute
   b. solution
   c. sols
   d. aerosol

4. Which of the following materials is a solvent?
   a. flour
   b. water
   c. sugar
   d. both a and b

5. It dissolves more substances than any other?
    a. sugar
    b. salt
    c. water
    d. pebble

I. Directions: Write **True** if the statement is correct and **False** if it is not.

6. All solutes dissolve in solvents.
7. Sugar is an example of a soluble substance.
8. A pinch of salt can easily be dissolved in water than in oil.
9. An enamel paint dissolves in water.
10. Chocolate powder will dissolve in hot water easily.

Lesson 2 Differentiating a Solute from a Solvent

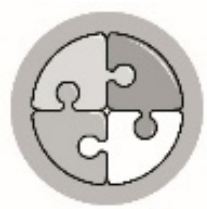

What drinks do you usually prepare during breakfast? It could be coffee, milk or chocolate powder mixed with a hot water. Have you not wondered which of those substances does the dissolving or the substance that is being dissolved?

What's In

Choose the letter of the correct answer. Write your answer on your answer sheet.

1. Which of the following illustrations is an example of a mixtures?

a. 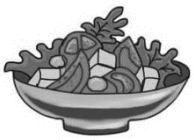

b. 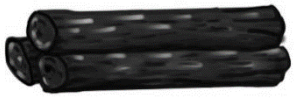

c. 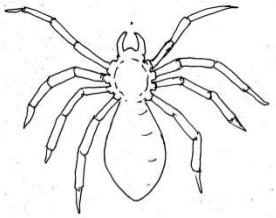

d. 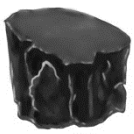

2. Mixtures can be solid, liquid or gas. It can be homogeneous or heterogeneous and are made up of two or more components. Which of the following mixtures where components are not visible?

   a. 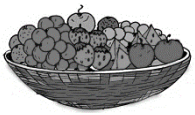

   b 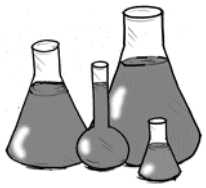 .

   c. 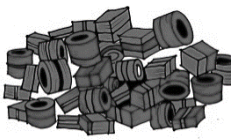

   d. 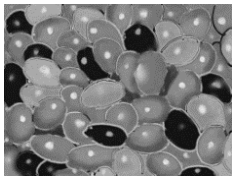

3. Which of these best describes a heterogeneous mixture?
   a. The components are not visible.
   b. They show only one phase.
   c. They have components that are not uniform.
   d. They have the same properties.

4. Which of the statements/phrase best describes a solution?
   a. Solution is formed when one substance dissolves in another substance.
   b. Solutions are heterogeneous mixtures.
   c. Pizza, halo-halo and fruit salad are examples of a solution.
   d. Both B and C

5. What are the 2 types of mixtures? _____ and _____.

What's New

Activity 1

Answer the following questions in few complete statements. Write your answer in your Science Journal.

• If you mix water and coffee, what will happen? Which substance will be dissolved?

• What substance dissolves it? Which is solvent? Which is solute?

What is It

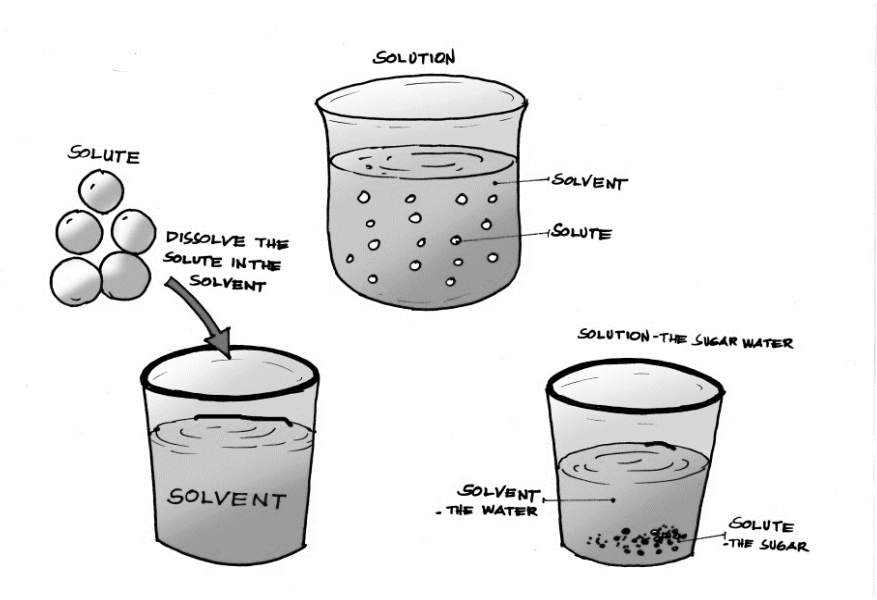

When one substance dissolves into another, a solution is formed. A solution is a homogenous mixture consisting of a solute dissolved into a solvent.

A solvent is a substance that does the dissolving or it is a substance used to dissolve a solute. It is of a larger amount. A solute dissolves or the substance that is being dissolved, it is of smallest amount. Water is called the universal solvent because it dissolves more substances than any other. There are solutes that can be dissolved in solvent, it is called soluble. However, there also substances that cannot be dissolved in solvent, it is called insoluble.

What's More

Activity 1.1

Direction: Classify each substance as solute or solvent. Do it in your Science journal or notebook.

1. buko juice
2. water
3. sugar
4. coffee powder
5. salt

Put a ✓whether the given solute is soluble and X if not soluble in the solvent paired with them.

6. enamel paint-water
7. flour-oil
8. salt-vinegar
9. sugar-water
10. powdered milk-hot water

What I Have Learned

Directions: Complete the statements below by choosing the correct answers from the given choices in the box. Write the complete paragraph in your Science journal.

solvent	solute	soluble	insoluble	greater	smaller

I learned that.....

A _____ is a substance used to dissolve a _____. It is of the _____ amount. While a _____ is a substance that is being dissolved. It is of the _____amount. There are substances that can be dissolved in the given solvent, it is called _____. While the materials that can't be dissolved is called _____.

What I Can Do

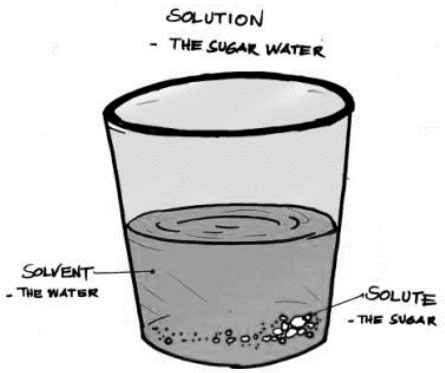

Directions: Answer the following questions below. Write your answer in your Science journal

Assessment

1. Based from the given illustration, which is the solute? Which is the solvent?

   _____

2. How is the solute being dissolved in the given solvent?

   _____

Choose the letter of the best answer. Write the chosen letter on a separate sheet of paper.

1. Which happens if you mix juice powder with water?
   a. The juice powder will dissolve in water.
   b. The juice powder will form a layer.
   c. The juice powder will not dissolve in water.
   d. The juice powder will settle at the bottom of the water.

2. What substance dissolves most substance?
   a. water
   b. oil
   c. paint
   d. sugar

3. What will happen if we add leaves to water?
   a. The leaves will dissolve in water.
   b. The leaves will not dissolve in water.
   c. The leaves will partially dissolve in water.
   d. Both A and B

4. What is the solvent in a cup of milk?
   a. sugar
   b. milk powder
   c. water
   d. sugar and milk

5. Which of the following substances can be dissolved in water?
   a. oil
   b. enamel paint
   c. salt
   d. both a and b

6. Which of the following substances is an example of a solute?
    a. pepper
    b. water
    c. vinegar
    d. soy sauce

7. Which of the following substances does not dissolve in water?
    a. sugar
    b. pepper
    c. oil
    d. milk powder

8. What do you call the substance that can be dissolved in the given solvent?
    a. soluble
    b. insoluble
    c. sol
    d. emulsion

9. If you mix hot water and milk powder, what will happen?
    a. The milk powder will dissolve in water
    b. The milk powder will form a layer.
    c. The milk powder will not dissolve in hot water.
    d. None of the above

10. In a solution, what do you call the substance in a larger amount?
    a. solute
    b. solvent
    c. sols
    d. none of the above

Additional Activities

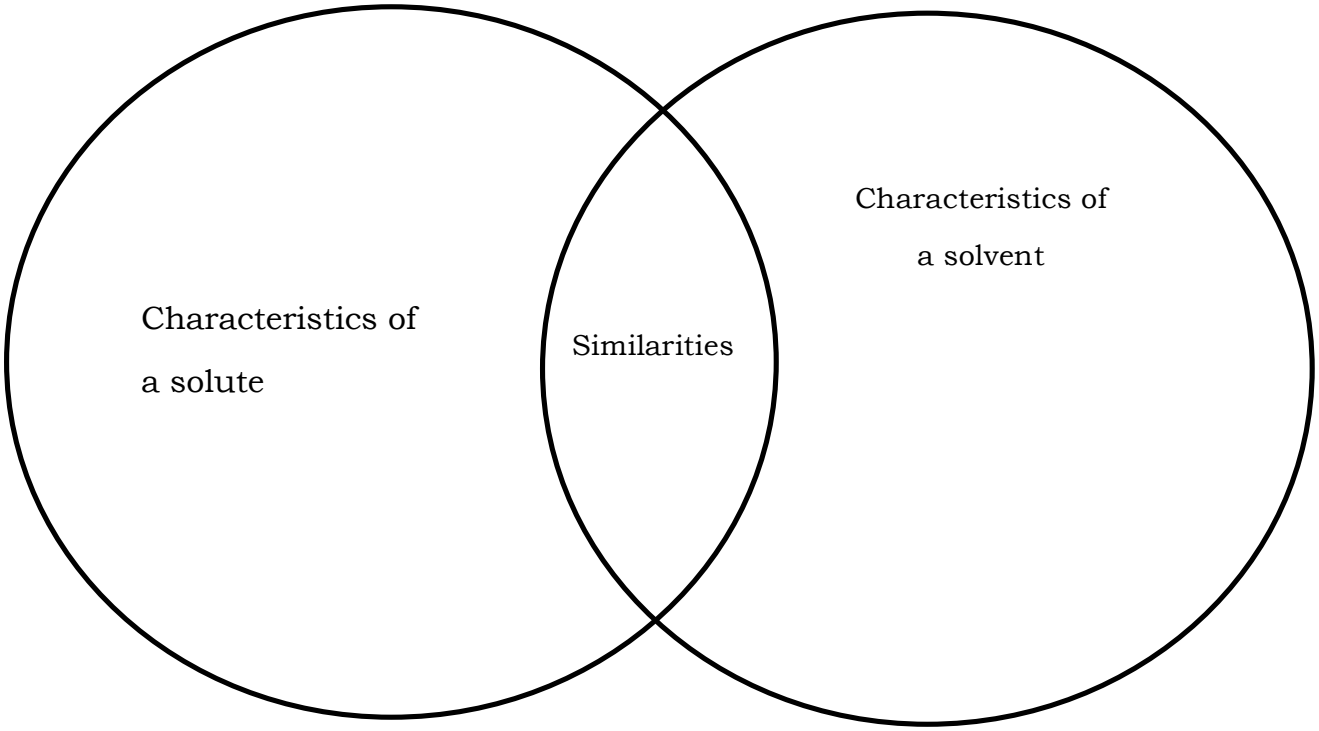

Directions: Complete the Venn diagram by identifying the difference between a solute and a solvent.

Answer Key

What I Know	What's More	Assessment
1. C 2. B 3. B 4. B 5. C 6. false 7. true 8. true 9. false 10.true	Activity 1.1 1. solvent 2. solvent 3. solute 4. solute 5. solute 6. X 7. X 8. / 9. / 10. /	1. A 2. A 3. B 4. D 5. A 6. C 7. C 8. A 9. A 10.B

What's In 1. A 2. B 3. C 4. A 5. homogeneous and heterogeneous mixture	What I can do solute-sugar solvent-water the sugar will dissolve in water thoroughly	

References

K to 12 Curriculum Guide in Science S6MT-Iac-1, p. 81

Padpad Evelyn, C. (2017). The New Science Links Worktext in Science and Technology 6. 856 Nicanor Reyes, Sr. St, Manila Philippines. Rex Book Store, INC.

For inquiries or feedback, please write or call:

Department of Education - Bureau of Learning Resources (DepEd-BLR)

Ground Floor, Bonifacio Bldg., DepEd Complex
Meralco Avenue, Pasig City, Philippines 1600

Telefax: (632) 8634-1072; 8634-1054; 8631-4985

Email Address: blr.lrqad@deped.gov.ph * blr.lrpd@deped.gov.ph